ETONBURY ACADEMY

BEST BEDFORDSHIRE SCHOOLS TRUST

Information for Parents on Key Stage 2 SATs

ETONBURY ACADEMY

BEST BEDFORDSHIRE SCHOOLS TRUST

What does SATs stand for?

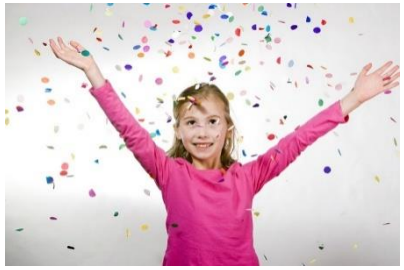

Statutory **A**ssessment **T**asks and Tests (also includes Teacher Assessment)

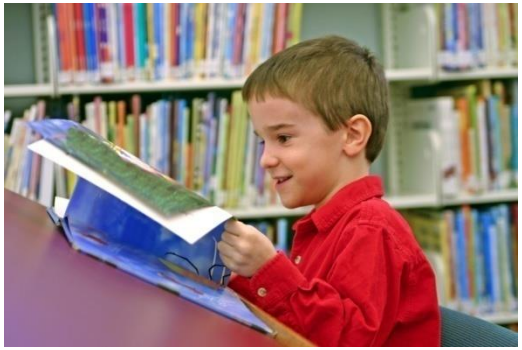

At the end of Key Stage 1 (at age 7) and at the end of Key Stage 2 (at age 11)

ETONBURY ACADEMY

BEST BEDFORDSHIRE SCHOOLS TRUST

What does teacher assessment involve and is it different from testing?

- Teacher assessment draws together everything the teacher or teachers know about a child, including normal class lessons, observations, marked work and school assessments.
- Teacher assessment is not a ‘snapshot’ like tests and is therefore more reliable.
- Due to the above, there can be a difference between teacher assessment results and test levels.

Teacher Assessments:

- **English:**
- Speaking and Listening
- Reading
- Writing
- **Maths:**
- Using and Applying
- Number and Algebra
- Shape, Space and Measures
- Handling Data

ETONBURY ACADEMY

BEST BEDFORDSHIRE SCHOOLS TRUST

Teacher Assessments: (cont.)

- **Science:**
- Scientific Enquiry
- Life Processes
- Materials and their Properties
- Physical Processes

ETONBURY ACADEMY

BEST BEDFORDSHIRE SCHOOLS TRUST

When do KS2 tests happen?

- This year the test dates will be from Monday 13th to Thursday 16th May.
- Please avoid taking your child out of school during this time and in the weeks leading up to the tests.
- This will be a busy week!

ETONBURY ACADEMY

BEST BEDFORDSHIRE SCHOOLS TRUST

What do the tests involve?

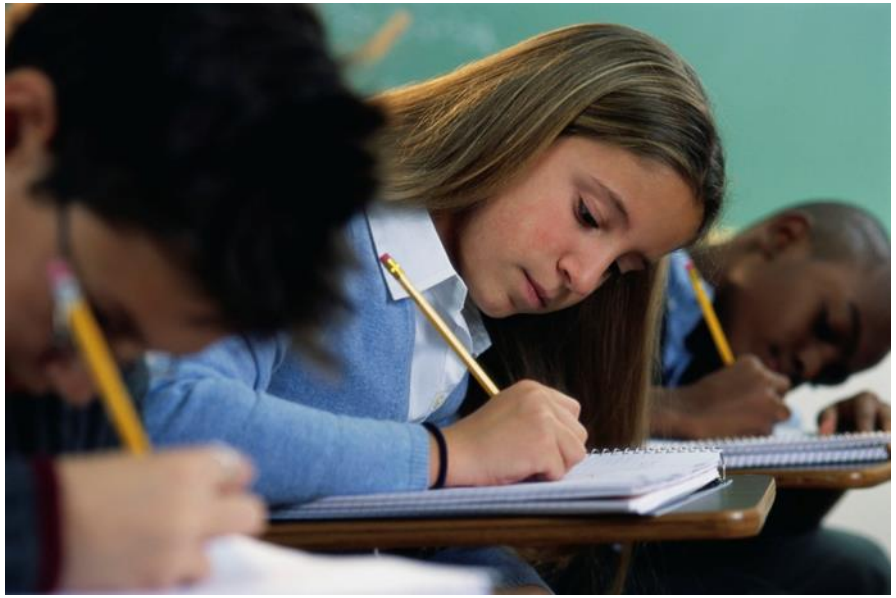

ETONBURY ACADEMY

BEST BEDFORDSHIRE SCHOOLS TRUST

Year 6 English SATS

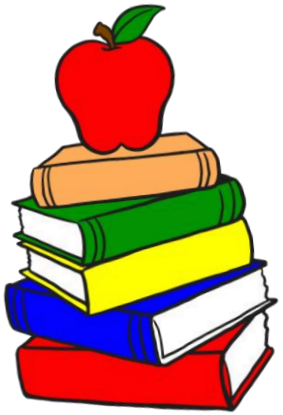

- Reading
- Grammar, Punctuation, Spelling

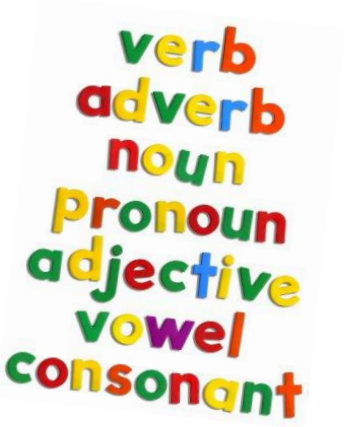

Monday
Grammar, Punctuation and Spelling (SPAG)

- 2 parts to the paper

Paper 1: Grammar and Punctuation

Paper 2: Spelling

ETONBURY ACADEMY

BEST BEDFORDSHIRE SCHOOLS TRUST

Grammar and Punctuation

2017 national curriculum tests

Key stage 2

English grammar, punctuation and spelling

Paper 1: questions

First name						
Middle name						
Last name						
Date of birth	Day		Month		Year	
School name						
DfE number						

45 minutes

ETONBURY ACADEMY

BEST BEDFORDSHIRE SCHOOLS TRUST

Grammar and Punctuation: the questions

- All questions will be worth 1 mark
- Multiple choice or short answers
- All questions can be read to the children

ETONBURY ACADEMY

BEST BEDFORDSHIRE SCHOOLS TRUST

Multiple choice – circle

6 Circle the correct **verb form** in each underlined pair to complete the sentences below.

The last place I saw Jack and Gwen __was / were__ in the playground.

At the museum, there __was / were__ many interesting exhibits.

The bikes __was / were__ lined up for the start of the race.

1 mark

ETONBURY ACADEMY

BEST BEDFORDSHIRE SCHOOLS TRUST

Multiple choice – underline

Underline the subordinate clause in this sentence.

I would love to climb a mountain even though it would be hard work.

1 mark

ETONBURY ACADEMY

BEST BEDFORDSHIRE SCHOOLS TRUST

Multiple choice – ticking

1 Tick the sentence that must end with a **question mark**.

Tick **one**.

- Why he went there was a mystery ☐
- What he thinks about the problem is anyone's guess ☐
- When are your cousins expected to arrive ☐
- How they would get to the match was unclear ☐

1 mark

ETONBURY ACADEMY

BEST BEDFORDSHIRE SCHOOLS TRUST

Inserting punctuation

46 Insert two **hyphens** in the correct places in the sentence below.

The children have been busy cooking some healthy sugar free snacks and learning some well known traditional songs for visitors to enjoy.

1 mark

ETONBURY ACADEMY

BEST BEDFORDSHIRE SCHOOLS TRUST

Contractions – using apostrophes

Write the correct contractions of these words.

should have _____

will not _____

1 mark

ETONBURY ACADEMY

BEST BEDFORDSHIRE SCHOOLS TRUST

Spelling test

- 15 minutes
- 20 spellings will be read to the children
- Each spelling is worth 1 mark

1. Sam is _____ to play football at playtime.
2. Use a ruler to draw a _____ line.
3. Being dizzy is a strange _____.
4. Lauren was _____ before her first swimming lesson.
5. The bird found a _____ of bread.

ETONBURY ACADEMY

BEST BEDFORDSHIRE SCHOOLS TRUST

Tuesday
Reading paper

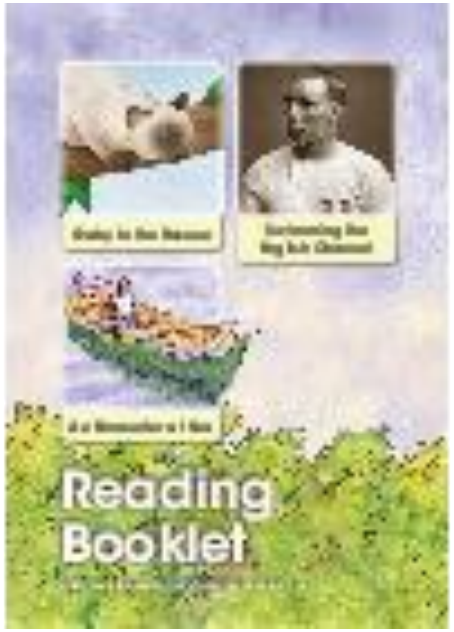

1 hour

ETONBURY ACADEMY

BEST BEDFORDSHIRE SCHOOLS TRUST

Tuesday
Reading paper

- 2 booklets

Booklet 1: Reading booklet

Booklet 2: Answer booklet

Text types

- Fiction
- Non-fiction
- Other texts such as poetry or classical texts

ETONBURY ACADEMY

BEST BEDFORDSHIRE SCHOOLS TRUST

Reading paper: the questions

- 50 marks available
- Questions are worth between 1 and 3 marks requiring written answers
- Multiple choice

ETONBURY ACADEMY

BEST BEDFORDSHIRE SCHOOLS TRUST

Only use the text!

- The children should forget everything they know about the topic the text is based on and only use what’s in front of them.

ETONBURY ACADEMY

BEST BEDFORDSHIRE SCHOOLS TRUST

One mark questions

3 In the paragraph beginning: *Mind made up...* Gaby says to the cat, *'You're out of luck...'*

In what way does Gaby think the cat is out of luck?

_____

_____ **1 mark**

ETONBURY ACADEMY

BEST BEDFORDSHIRE SCHOOLS TRUST

Look at the section headed: ***Safe to swim?***

Find and **copy one** word which shows that swimming the Channel is illegal in France.

_____

1 mark

ETONBURY ACADEMY

BEST BEDFORDSHIRE SCHOOLS TRUST

Draw lines to match each section to its main content.

One has been done for you.

Section	Content
The first Channel swimmer	summarises key information about swimming the Channel
Frequently asked questions	shows contrasting viewpoints about swimming the Channel
Safe to swim?	gives information about the origins of swimming the Channel
Celebrity swimmer	highlights the continuing attractions of swimming the Channel

1 mark

ETONBURY ACADEMY

BEST BEDFORDSHIRE SCHOOLS TRUST

Two mark questions

10 Look at page 5.

What are **three** ways the cat shows it does not enjoy Gaby trying to rescue it?

1. _____

2. _____

3. _____

2 marks

ETONBURY ACADEMY

BEST BEDFORDSHIRE SCHOOLS TRUST

Three mark questions

33 Look at page 9.

How is the whale made to seem mysterious?

Explain **two** ways, giving evidence from the text to support your answer.

3 marks

ETONBURY ACADEMY

BEST BEDFORDSHIRE SCHOOLS TRUST

Multiple choice questions

2 Look at the first paragraph, beginning: *A Siamese cat...*

Gaby pulled the cardigan tighter around her.

Why does Gaby do this?

Tick **one**.

- She is thinking of wrapping the cat in her cardigan. ☐
- She is worried about damaging the cardigan. ☐
- She is feeling cold. ☐
- She is worried the cardigan will be difficult to climb in. ☐

1 mark

ETONBURY ACADEMY

BEST BEDFORDSHIRE SCHOOLS TRUST

...the 'putt-putt' of her engine was lost in the big, quiet stillness of the afternoon.

Choose the best words to match the description above. Circle both of your choices.

The boat was	**chugging**	**smoking**	**racing**	**roaring**	1 mark
along on the	**cold sea.**	**bubbling ripples.**	**smooth waters.**	**rocking tide.**	1 mark

ETONBURY ACADEMY

BEST BEDFORDSHIRE SCHOOLS TRUST

Reading in school

- All year 6 students are on accelerated reader.
- This programme tracks, monitors and recommends books for students to read that are challenging yet appropriate to their development as a reader.
- This is helping students challenge themselves and make progress as well as making them read for fun.

ETONBURY ACADEMY

BEST BEDFORDSHIRE SCHOOLS TRUST

Reading at home

- Things to get them to do:
- Read between the lines (based on clues in the text)
- Comment on the features (subheadings, bullet points) and why the author has used them
- Explain why the author has made specific word choices
- Explain WHY using BECAUSE

ETONBURY ACADEMY

BEST BEDFORDSHIRE SCHOOLS TRUST

MATHS

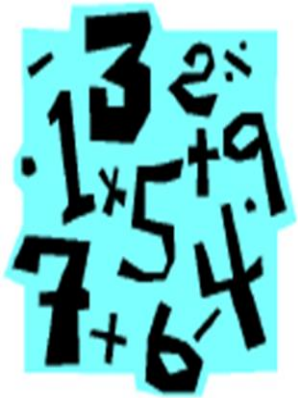

ETONBURY ACADEMY

BEST BEDFORDSHIRE SCHOOLS TRUST

What is my child tested on?

*Number
*Geometry
*Ratio
*Measurement
*Statistics

The Maths Tests

- What do the papers look like?

ETONBURY ACADEMY

BEST BEDFORDSHIRE SCHOOLS TRUST

Wednesday - Paper 1

- Arithmetic paper – context free questions
- Out of 40 marks
- Most questions worth 1 mark
- Tests addition, subtraction, multiplication, division
- Also tests fractions, decimals and percentages

- This is the new paper and is where most of our students will pick up a lot of marks.

ETONBURY ACADEMY

BEST BEDFORDSHIRE SCHOOLS TRUST

5 1,034 + 586 =

1 mark

ETONBURY ACADEMY

BEST BEDFORDSHIRE SCHOOLS TRUST

10 $\frac{4}{5} - \frac{1}{5} =$

1 mark

ETONBURY ACADEMY

BEST BEDFORDSHIRE SCHOOLS TRUST

22 12 – 6.01 =

1 mark

ETONBURY ACADEMY

BEST BEDFORDSHIRE SCHOOLS TRUST

Wednesday - Paper 2
Thursday - Paper 3

- Reasoning papers
- Out of 35 marks each
- Questions worth 1 or 2 marks
- Tests maths used in real life (a bit of everything)
- Lasts 40 minutes each

ETONBURY ACADEMY

BEST BEDFORDSHIRE SCHOOLS TRUST

8

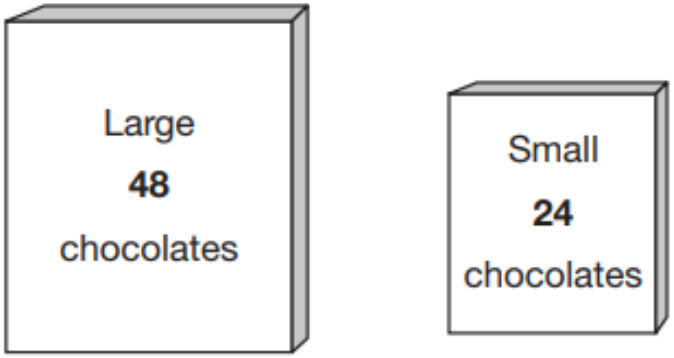

Ken buys 3 large boxes and 2 small boxes of chocolates.

Each large box has 48 chocolates. Each small box has 24 chocolates.

How many **chocolates** did Ken buy altogether?

Show your method

chocolates

2 marks

ETONBURY ACADEMY

BEST BEDFORDSHIRE SCHOOLS TRUST

9

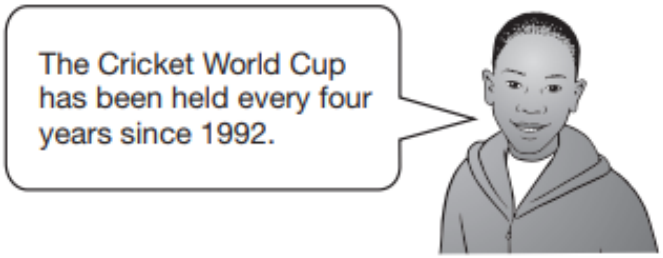

The list below shows the years in which the Cricket World Cup was held since 1992:

1992, 1996, 1999, 2003, 2007, 2011, 2015

Adam says,

Adam is **not** correct.

Explain how you know.

1 mark

ETONBURY ACADEMY

BEST BEDFORDSHIRE SCHOOLS TRUST

11

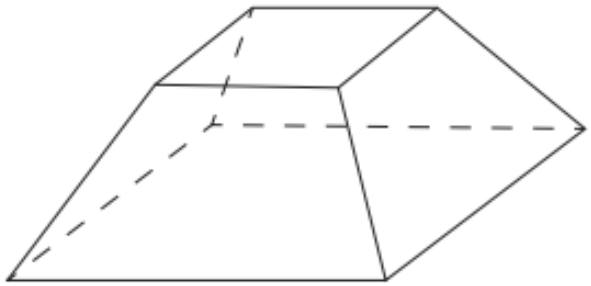

Here is a drawing of a 3-D shape.

Complete the table.

Number of faces	Number of vertices	Number of edges

2 marks

ETONBURY ACADEMY

BEST BEDFORDSHIRE SCHOOLS TRUST

13 Circle the improper fraction that is equivalent to $6\frac{7}{8}$

$\frac{67}{8}$ $\frac{48}{8}$ $\frac{62}{8}$ $\frac{55}{8}$ $\frac{76}{8}$

1 mark

14 $\frac{6}{5}$ $\frac{3}{5}$ $\frac{3}{4}$

Write these fractions in order, starting with the **smallest**.

☐ ☐ ☐

smallest

1 mark

ETONBURY ACADEMY

BEST BEDFORDSHIRE SCHOOLS TRUST

1

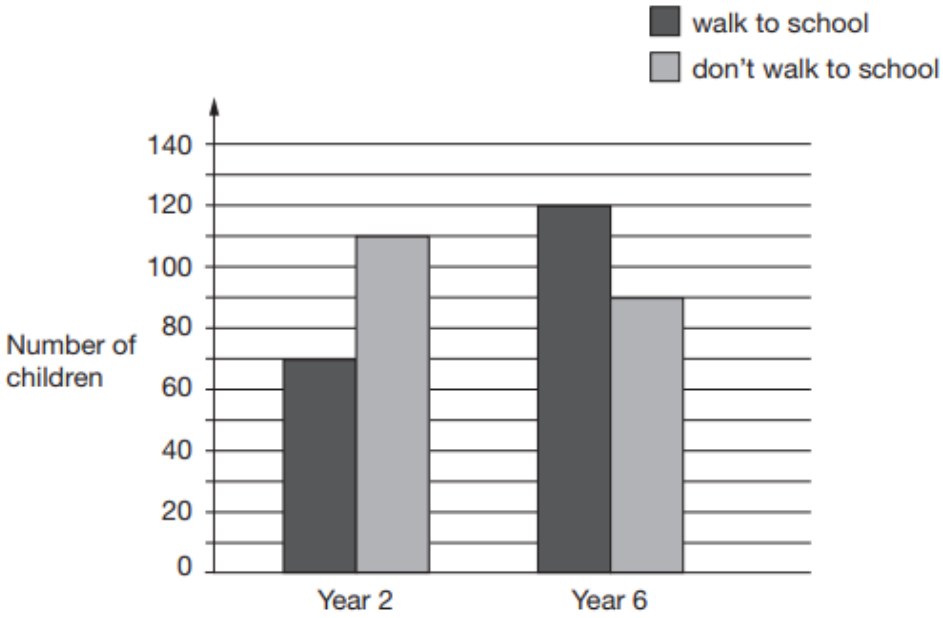

William asks the children in Year 2 and Year 6 if they walk to school.

This graph shows the results.

Altogether, how many children **don't** walk to school?

1 mark

ETONBURY ACADEMY

BEST BEDFORDSHIRE SCHOOLS TRUST

- How can you help your child prepare for SATs

* Mentally adding and subtracting numbers (not just small ones)
* Times tables and division facts (out of order)
* Reading and writing large and decimal numbers
* Count in 1s, 10s, 100s…..2s, 5s……4s, 6s, 8s forwards and backwards
* Using estimation
* Cook together, measuring ingredients on scales
* Tip out purse and count it, talk about prices and how they are written, especially looking at change

When doing anything Maths related ask them about their method and why they chose that method! Challenge if there is a quicker way!

ETONBURY ACADEMY

BEST BEDFORDSHIRE SCHOOLS TRUST

Written Methods … all found in your calculation policy

Addition –column addition.

Subtraction – column subtraction or a number line – think about the question.

Multiplication – grid method or column multiplication – most use column but grid is still perfectly fine to use if they get the correct answer!

Division – bus stop method for short and long division.

Never attempt to show a method to your child that they do not know – at this point its better to consolidate the learning they already have.

ETONBURY ACADEMY

BEST BEDFORDSHIRE SCHOOLS TRUST

How is SATs week organised?

- A timetable is issued to school, telling us on which days tests must be administered.
- We can determine at what time tests begin.
- All children must sit the tests on that day.
- Tests are completed in classrooms, with any displays that may help covered over.
- The LA monitor 10% of schools per year.
- Children are divided into groups for test administration to ensure they are properly supported and feel secure.

ETONBURY ACADEMY

BEST BEDFORDSHIRE SCHOOLS TRUST

How can we help?

- In school we have put a number of strategies into place:
- All staff in the school are working together to ensure that ‘ SATS type language’ is used in their lessons, so it becomes the norm for pupils.
- Rising Stars books have been ordered which allows pupils to practise real past SATS questions , this will encourage and develop both their skills and self confidence.
- We have invested in a range of ICT Programmes including SAT’s Bootcamp and Sumdog which allows the pupils to revise in a fun and interactive way.

How we can help- Homework Club.

- After school homework club Monday-Thursday 3.30-4.30. All welcome includes a biscuit.

ETONBURY ACADEMY

BEST BEDFORDSHIRE SCHOOLS TRUST

How we can help- Study Week

Workshops (External)	Workshops (Internal)	Workshops (Internal)
Positively Mad	Problem Solving	Weights and measures
Yoga	Mindfulness	Revision Techniques
Happy Puzzle	Healthy Eating	
	Motivation	

ETONBURY ACADEMY

BEST BEDFORDSHIRE SCHOOLS TRUST

How can parents help?

- The best help is by taking an interest in your child's learning and progress. Giving positive encouragement.
- Attending meetings and parents evenings.
- Supporting regular and thorough home learning.
- Fun websites: BBC Bitesize/Woodland Maths games.
- Not putting children under too much pressure.
- Ensuring children arrive for tests:
- - in good time
- - having had breakfast
- - having gone to bed at a reasonable time!

ETONBURY ACADEMY

BEST BEDFORDSHIRE SCHOOLS TRUST

How can parents help? Attendance

- Attendance throughout the Year is vital, not just during SATs week.

- We are now revising and covering SATS Skills every day, so for every day your child has off, that means they have missed valuable information.

ETONBURY ACADEMY

BEST BEDFORDSHIRE SCHOOLS TRUST

Important Dates.

- 19th-22nd Feb Study Skills Week.
- 25th Feb- 1st March – Mock SATS week.
- SATS Week 13th- 16th May.

ETONBURY ACADEMY

BEST BEDFORDSHIRE SCHOOLS TRUST

2019 Test Timetable

Date	Activity
Monday 13th May 2019	English SPAG Paper 1. Spelling Paper 2.
Tuesday 14th May 2019	English Reading
Wednesday 15th May 2019	Mathematics Paper 1: arithmetic Mathematics Paper 2: reasoning
Thursday 16th May 2019	Mathematics Paper 3: reasoning

ETONBURY ACADEMY

BEST BEDFORDSHIRE SCHOOLS TRUST

Reporting Results

- Reading, SPAG and maths tests are all externally marked.

  Test results are returned to the school in July and will be reported, along with teacher assessments, to parents by the end of the year.

So to sum it all up…

- https://www.youtube.com/watch?v=532MUvA81tM

ETONBURY ACADEMY

BEST BEDFORDSHIRE SCHOOLS TRUST

Hopefully this has been helpful and not daunting!

Thanks for coming along this evening!